Level 2

Count the number of objects. Circle the pairs. Write if the numbers are odd or even.

	Objects	Number of objects	Odd/ Even
(1)	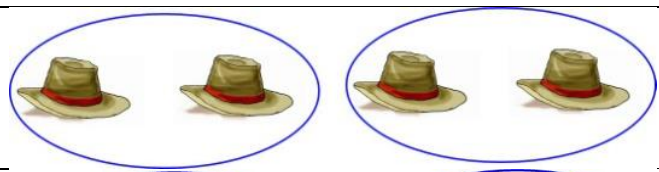		
(2)	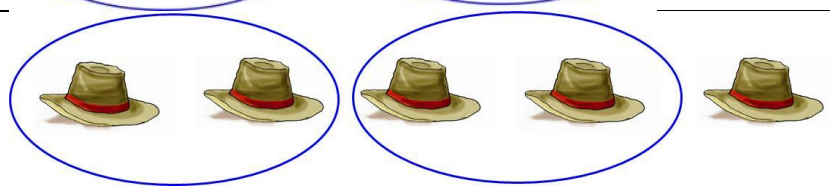		
(3)	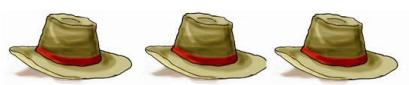		
(4)	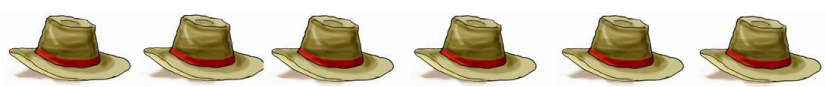		
(5)	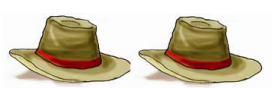		
(6)	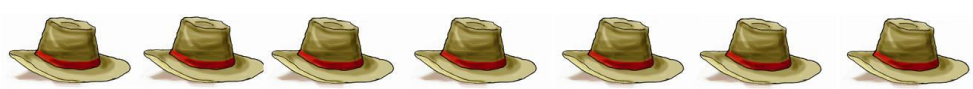		
(7)	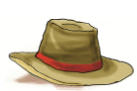		
(8)	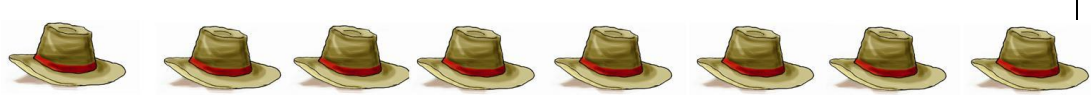		

Answer Key for the Worksheet

Count the number of objects. Circle the pairs. Write if the numbers are odd or even.

	Objects	Number of objects	Odd/ Even
(1)	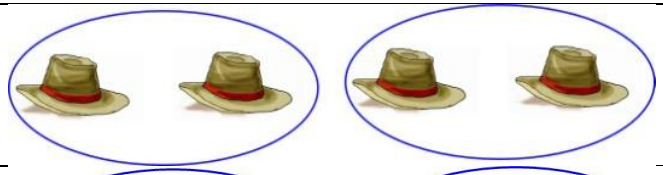	4	Even
(2)	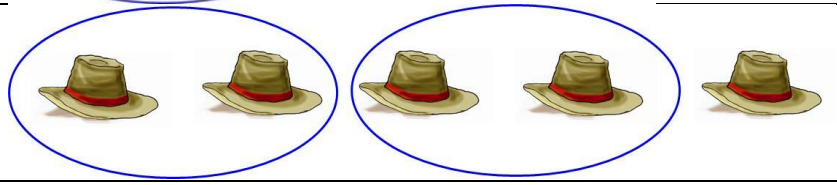	5	Odd
(3)	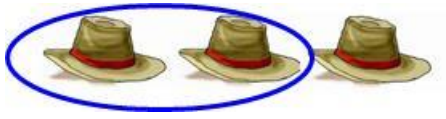	3	Odd
(4)	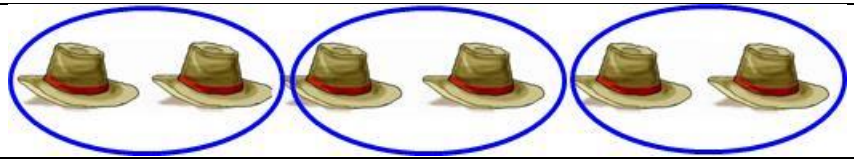	6	Even
(5)	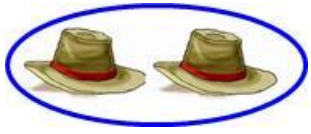	2	Even
(6)	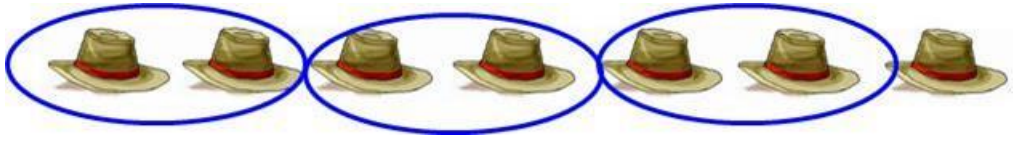	7	Odd
(7)	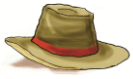	1	Odd
(8)	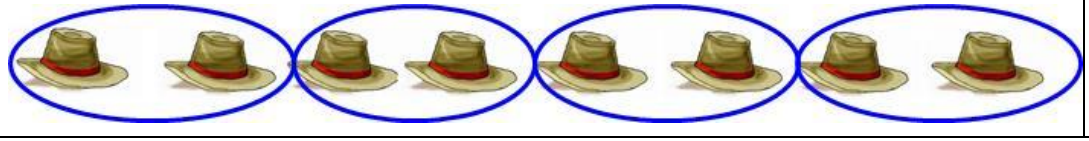	8	Even